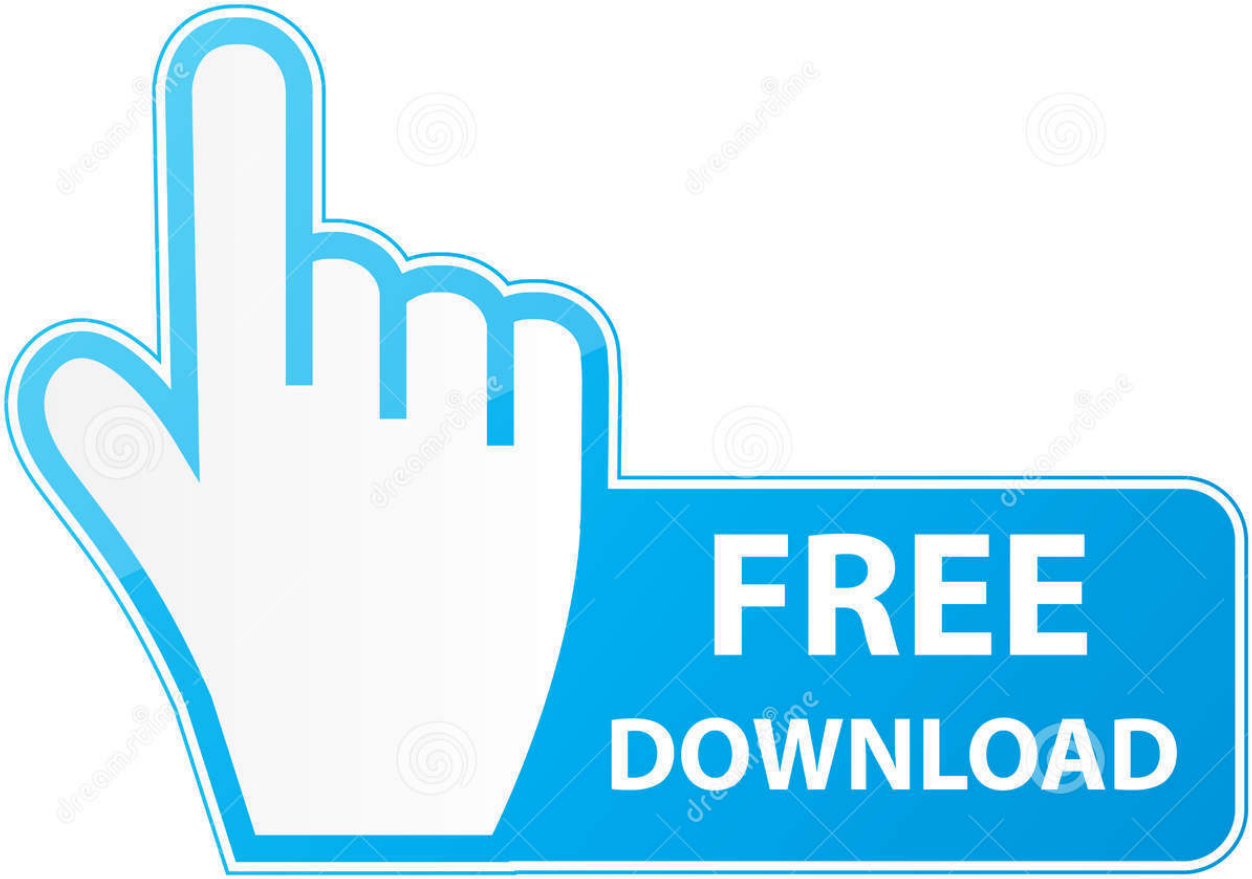

Download from
Dreamstime.com
This watermarked comp image is for previewing purposes only.
ID 35103813
© Yulia Gapeenko | Dreamstime.com

Paradisebirds Polly

1.

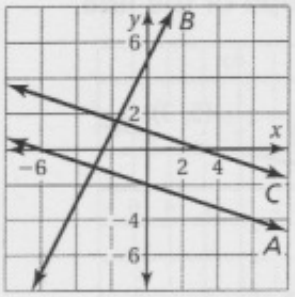

Refer to the graph.

a. Which lines have negative slopes?

b. Which line has the steepest slope?

c. Are any two of the lines parallel? Explain.

Draw a line through each point using the given slope. What do you notice about the two lines?

2.

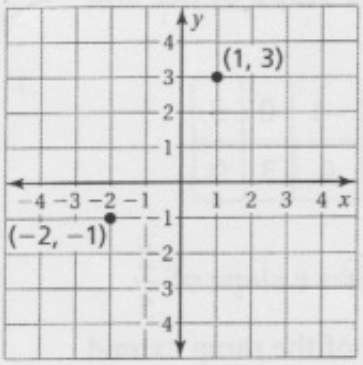

Slope $= -2$

3.

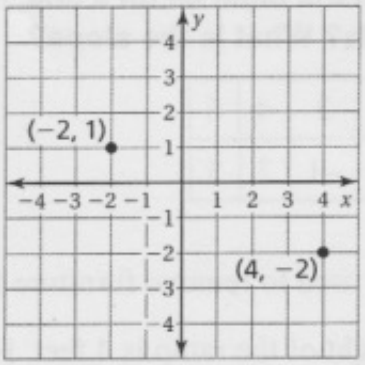

Slope $= \frac{1}{2}$

Find the slope of the line.

4.

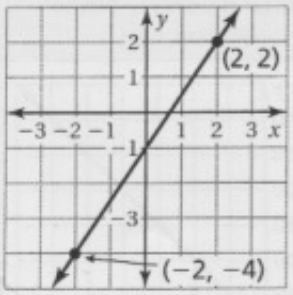

5.

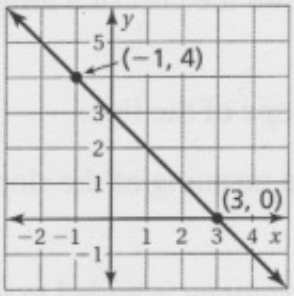

Find the slope of the line through the given points.

6. $(-1, -4), (1, 4)$

7. $(1, 2), (-3, 2)$

8.

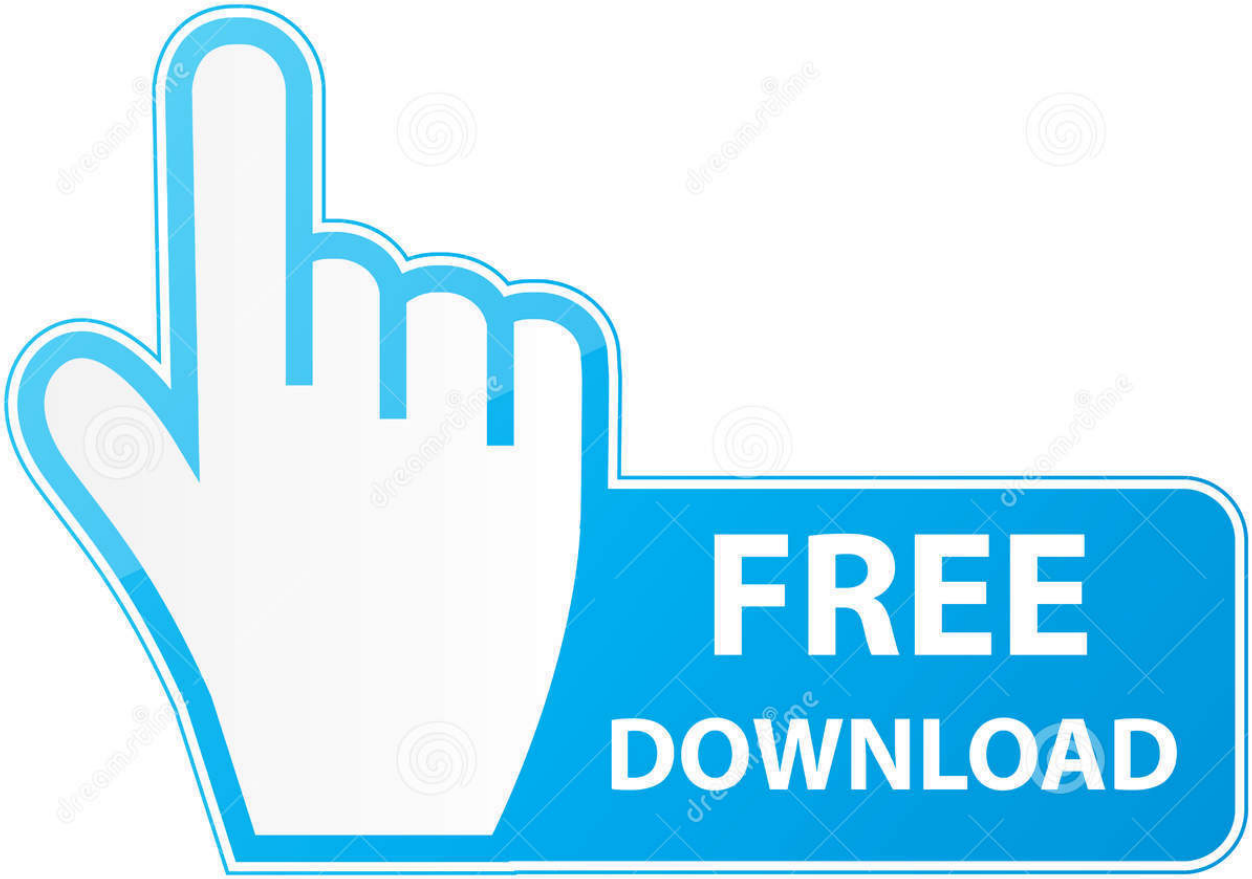

An awning covers a window that is 4 feet high. When the awning is opened, it extends 2 feet from the base of the window. Find the slope of the awning.

Download from
Dreamstime.com
This watermarked comp image is for previewing purposes only.

ID 35103813
© Yulia Gapeenko | Dreamstime.com

Miss Polly was housekeeper and cook, with Miss Phoebe to run errands, ... bed that had its dainty white frill, and its glazed calico curtains of gay paradise birds.

1dff872cbc